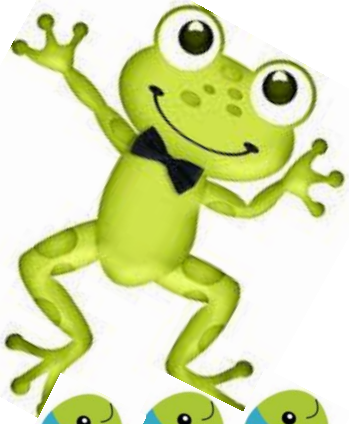

SEŠTEJ ALI ODŠTEJ

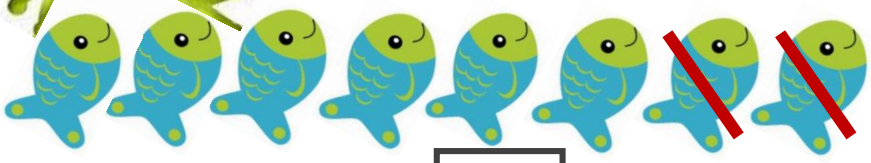

8 – 2 = ☐

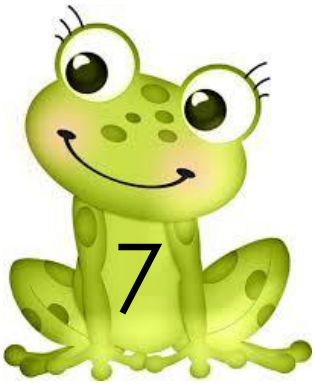

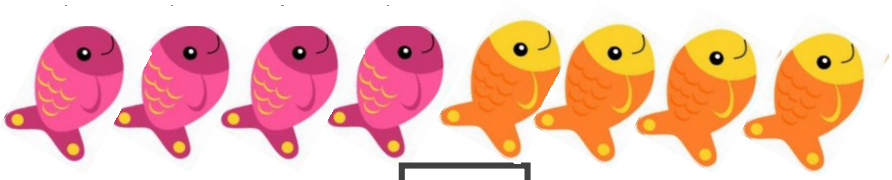

4 + 4 = ☐

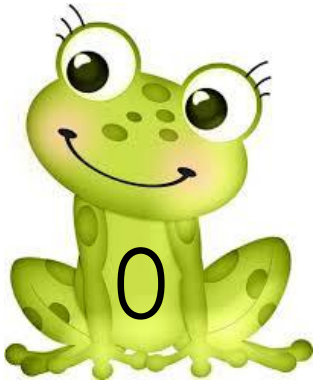

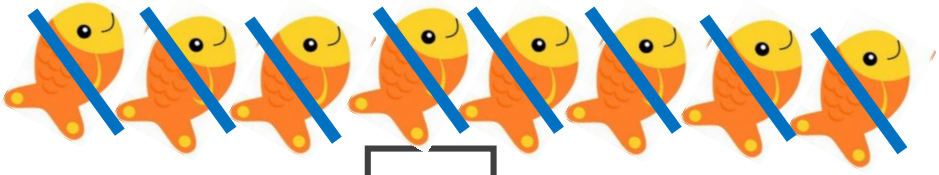

8 – 8 = ☐

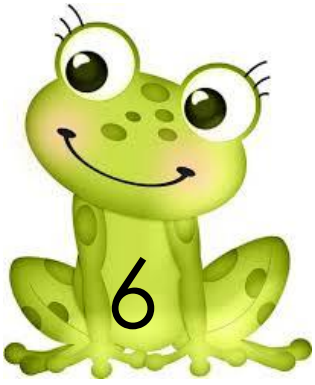

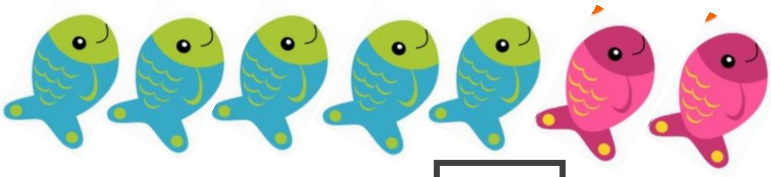

5 + 2 = ☐

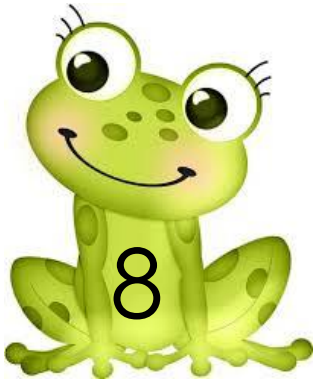